CHAPTER 5: TISSUE IDENTIFICATION

Name _____

Period _____

Below are twelve tissues that were drawn by a student who was looking at specimens under the microscope. Under each drawing, write the **full** classification of the tissue – be sure to include the primary tissue type as well.

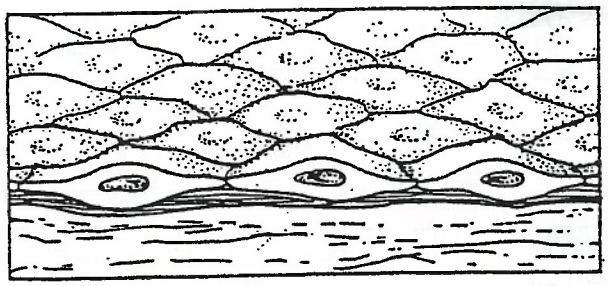

A. _____

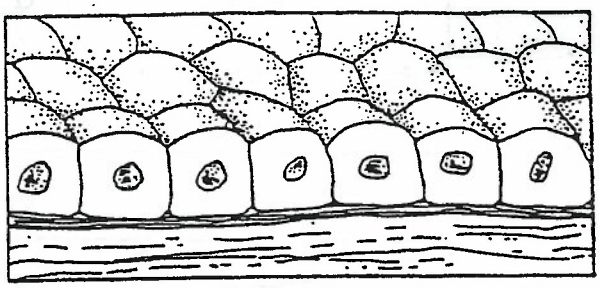

B. _____

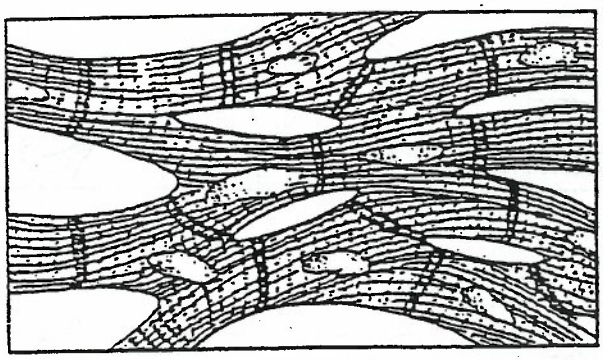

C. _____

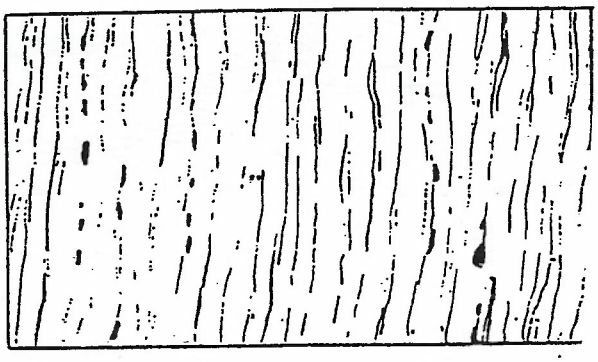

D. _____

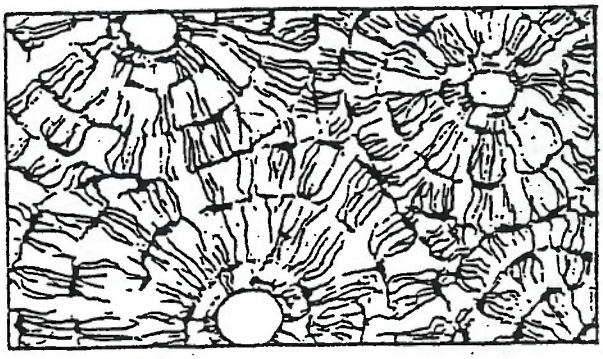

E. _____

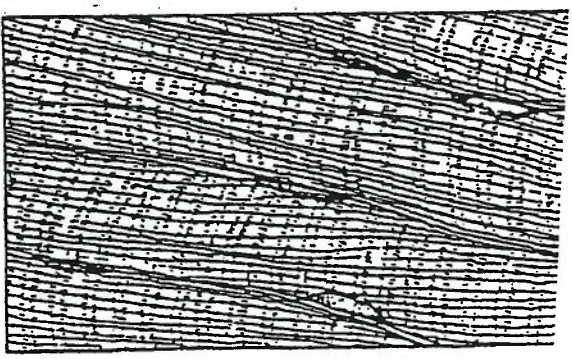

F. _____

Figure 4.1

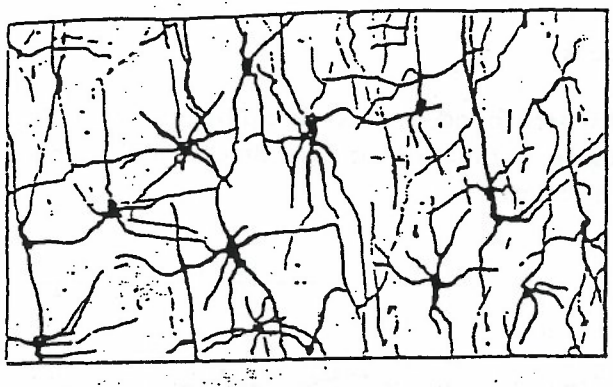

G. _____

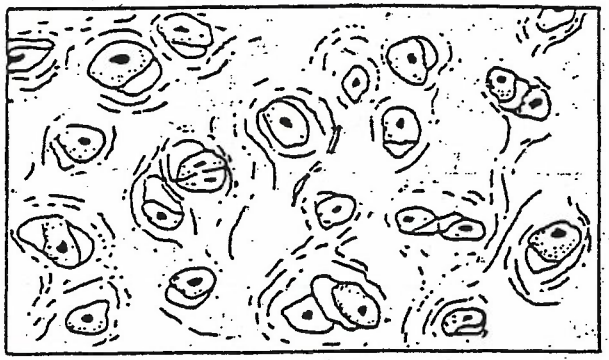

H. _____

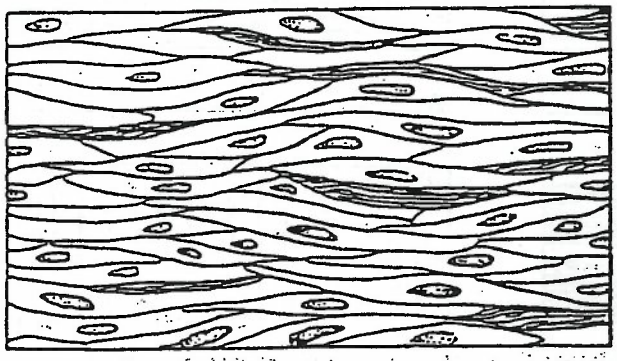

I. _____

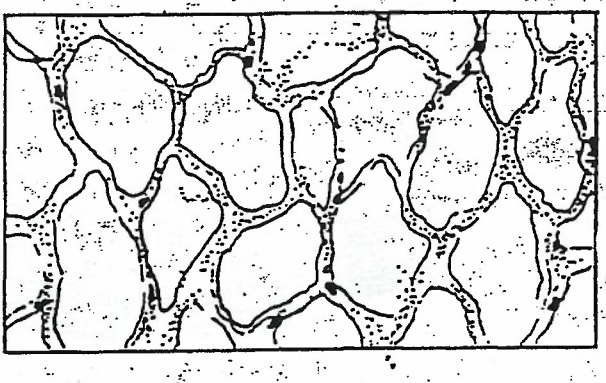

J. _____

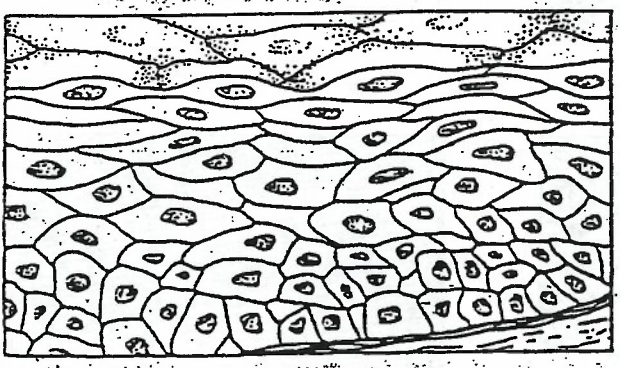

K. _____

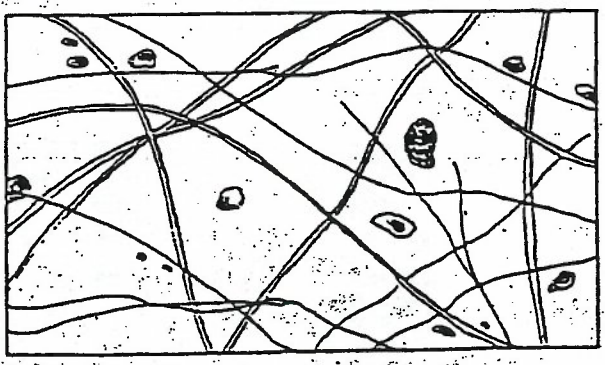

L. _____

Figure 4.1